EE658: VLSI Data Conversion Circuits; HW4

Nagendra Krishnapura (nagendra@iitm.ac.in)

due on 7 Nov. 2005

Submit all solutions by email as a single pdf file; $0.18\,\mu$m technology parameters: $V_{Tn} = 0.5$ V; $V_{Tp} = 0.5$ V; $K_n = 300\ \mu\text{A}/V^2$; $K_p = 50\ \mu\text{A}/V^2$; $A_{VT} = 3.5\,mV\,\mu$m; $A_\beta = 1\%\,\mu$m; $V_{dd} = 1.8$ V; $L_{min} = 0.18\ \mu$m, $W_{min} = 0.24\ \mu$m;

1. Fig. 1 shows a two step flash converter without error correction. The overall resolution is $N = M + K$ bits. The error in each block is shown as an analog voltage referred to either the input or the output. i.e. The mth transition of A/D1 occurs at $mV_{LSB1} + V_{e,A/D1}[m]$ and the mth output of D/A is $mV_{LSB1} + V_{e,D/A}[m]$. $0 \le m \le 2^M - 1$ and $0 \le k \le 2^K - 1$. $V_{LSB} = V_{ref}/2^N$ is the LSB voltage of the overall converter.

   (a) Derive the value of the input V_{in} which corresponds to m^{th} transition of A/D1. You should get an expression that combines the errors from different components.

   (b) Derive the value of the input V_{in} which corresponds to k^{th} transition of A/D2. Assume that A/D1 is between m^{th} and $(m+1)^{\text{th}}$ transitions.

   (c) In the result from (a) above, assume that the different terms contribute equally to the total error, which is constrained to $0.5V_{LSB}$. Calculate the individual errors in terms of V_{ref}.

   (d) In the result from (b) above, assume that the different terms contribute equally to the total error, which is constrained to $0.5V_{LSB}$. Calculate the individual errors in terms of V_{ref}.

   (e) Calculate the allowable errors in each component for a 8 bit converter, for $M = 5, K = 3$ and $M = 4, K = 4$. Express the accuracy as an effective number of bits (A component with a voltage range V_{ref} has an L bit accuracy if its error magnitude is less than $V_{ref}/2^{L+1}$, i.e. half LSB at L bits). If (c) and (d) give different error constraints for the same component, use the more conservative constraint.

2. Assume that you have a 2 step flash A/D converter (no digital error correction) with 2 bits in each stage. All components other than the residue amplifier are ideal. Sketch the A/D characteristics for the following cases. Compare it with the ideal characteristics.

   (a) (2 pts.) The amplifier has a gain $G > 4$

   (b) (2 pts.) The amplifier has a gain $G < 4$

   (c) (2 pts.) The amplifier has an input referred offset $V_{os} > 0$

   (d) (2 pts.) The amplifier has an input referred offset $V_{os} < 0$

3.

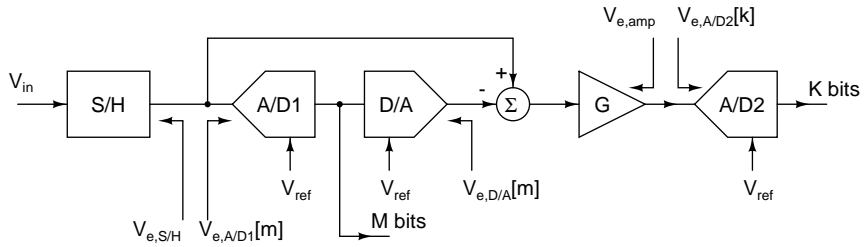

Figure 1:

Four alternative architectures for a 12 bit

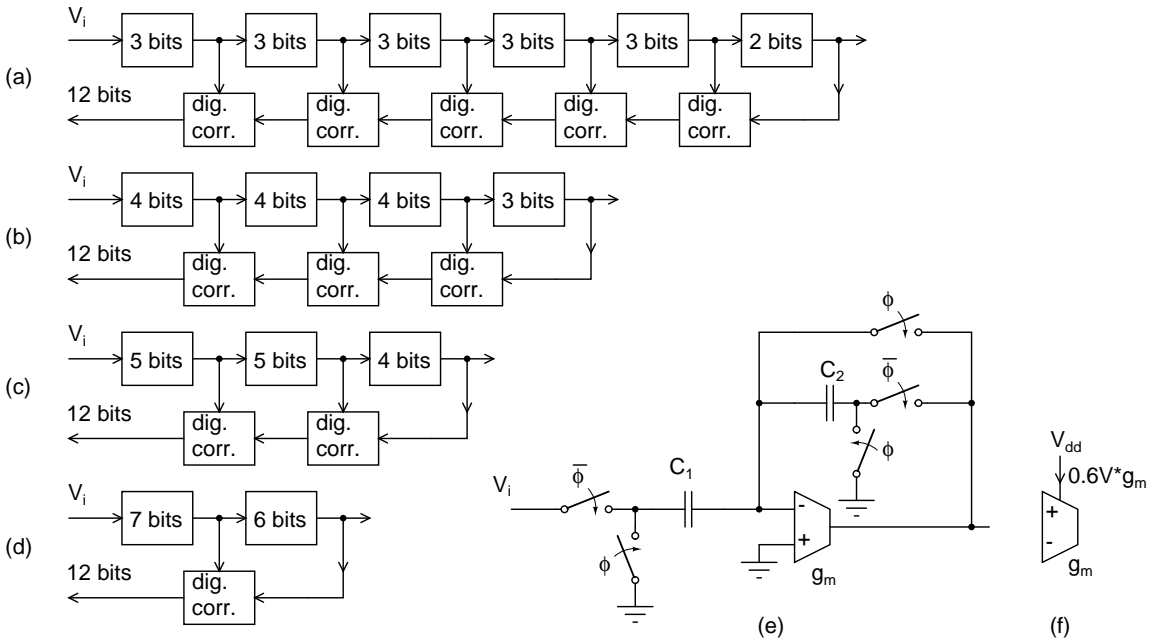

Figure 2:

100 MS/s A/D converters are shown in Fig. 2(a-d). The interstage amplifiers use the topology in Fig. 2(e). They use a single stage opamp, shown in Fig. 2. For each architecture, calculate the following and tabulate the results. V_{ref} is 1 V for all stages.

(a) Interstage gains required.

(b) Capacitance values in each stage. Assume that the input referred noise of the amplifier is kT/C_1 and that the rms noise needs to be lower than 0.1 LSB of the following stages. The minimum realizable capacitance is 100 fF.

(c) DC gain required in each opamp.

(d) Unity gain frequency ω_u of each opamp, and corresponding g_m (assuming a first order opamp). Consider only the amplification phase.

(e) Unity gain frequency $\omega_{u,loop}$ of each amplifier. This will determine the minimum value for the second pole of the opamp.

(f) Total number of comparators for each architecture.

(g) Total current consumption in the opamps. Assume that the current required to realize a transconductor g_m is $(g_m \times 0.6\,\text{V})$. (Fig. 2(f))

(h) Total current consumption of the ADC assuming that each comparator consumes 20 μA.

(i) Latency-Assume that each pipelined stage takes one clock cycle and each digital correction takes one clock cycle.

Compare the architecture on the following grounds-Total power consumption, power consumption in the opamps, total capacitance, highest loop gain unity frequency $\omega_{u,loop}$ to be realized, number of comparators.

This problem is designed to give you a feel for the tradeoffs. Since each error source is considered in isolation, and some error sources such as the second pole of the opamp are omitted entirely, the current comsumption in a real 12 bit converter will be higher. However, the comparative numbers provide a realistic idea of the tradeoffs involved.

4.

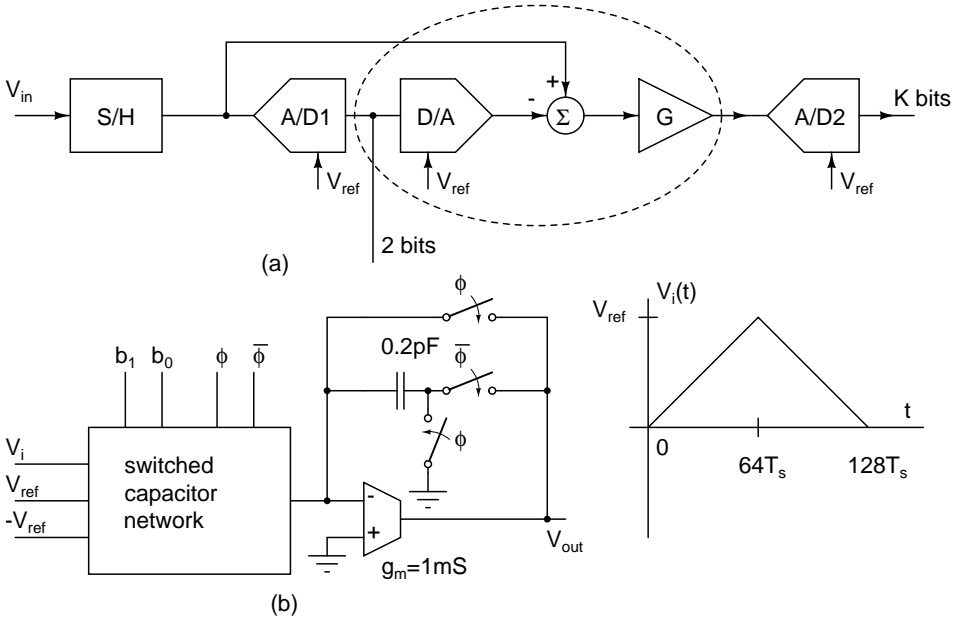

The circuit in Fig. 3(b) is used for the DAC and residue amplifier in the pipelined A/D converter of Fig. 3(a). The first stage has 2 bits. Complete the design of the residue amplifier and simulate it with the input waveform shown. The sampling rate is 100 MHz. For the A/D outputs $b_{1,0}$, you can assume ideal waveforms corresponding to V_{in}.

V_in
S/H
A/D1
D/A
Σ
G
A/D2
K bits
V_ref
V_ref
V_ref
2 bits
(a)
b_1 b_0 φ φ̄
V_i
V_ref
-V_ref
switched capacitor network
0.2pF
φ
φ̄
φ
V_out
g_m=1mS
(b)
V_ref
V_i(t)
t
0
64T_s
128T_s

Figure 3: